Joyful Maths With Ruth

Maths In ~~Motion~~ SPACE

Workbook

Lesson 2: The Moon

To join in please bring:

Playdough, piece of string (at least 50cm long), and egg (can make one out of playdough), a calculator

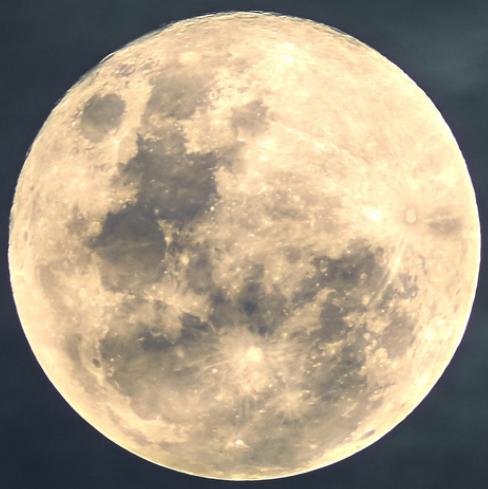

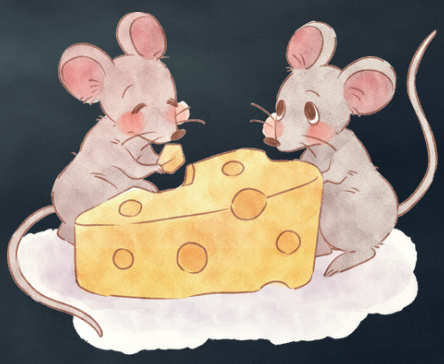

How far is it to the moon?

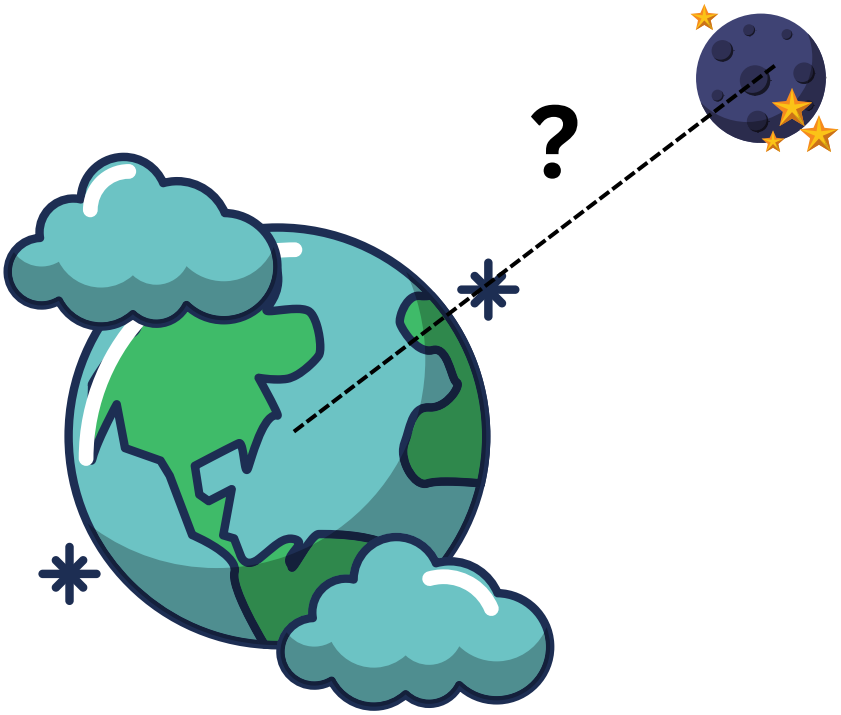

What shape did you create with your palydough and string?

Draw it:

Circles

The **radius** is the distance from the ..... to the ..... of the circle.

It is the same length, no matter which direction is it going.

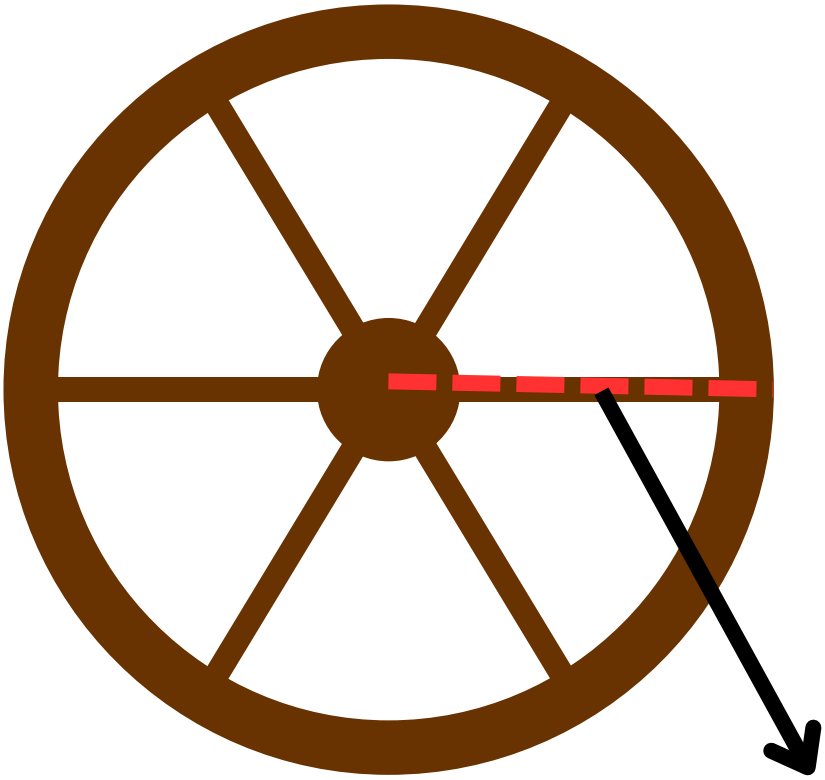

Measure the radius:

.....

The moon’s orbit

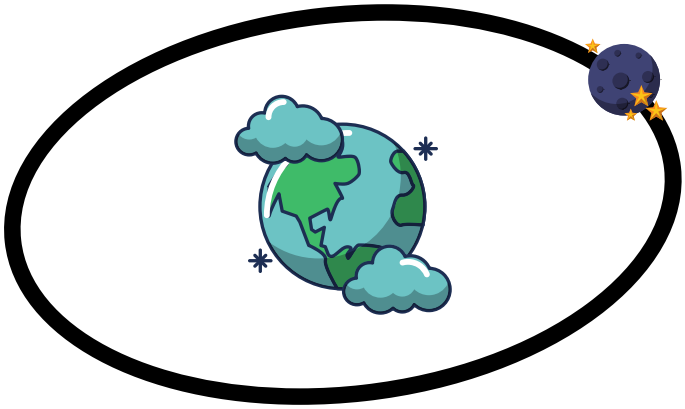

The moon orbits in an .....

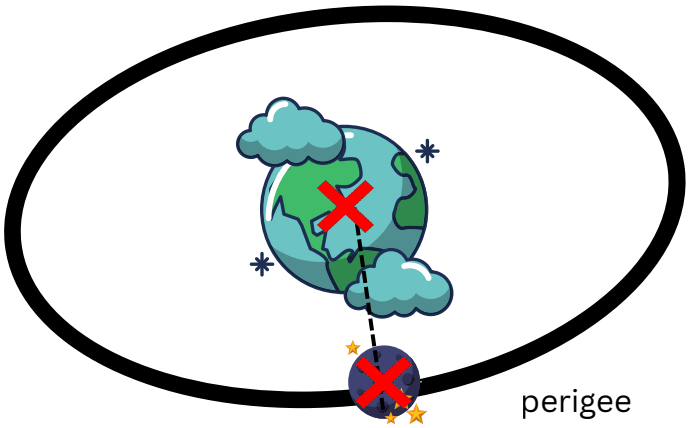

At the **perigee** (closest point) it is ..... km from the earth

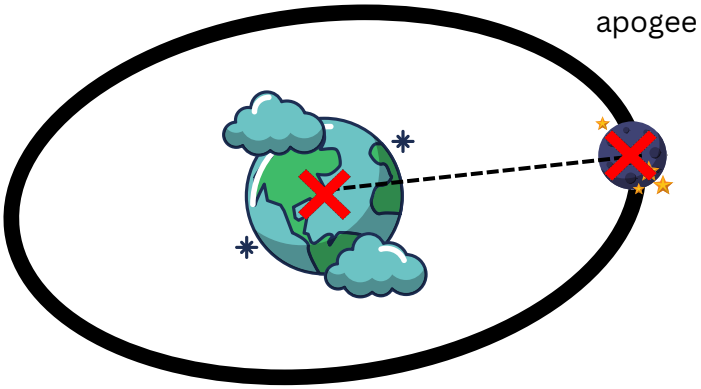

At the **apogee** (furthest point) it is ..... km from the earth

Joyfulmathswithruth

Apollo 11's flight path

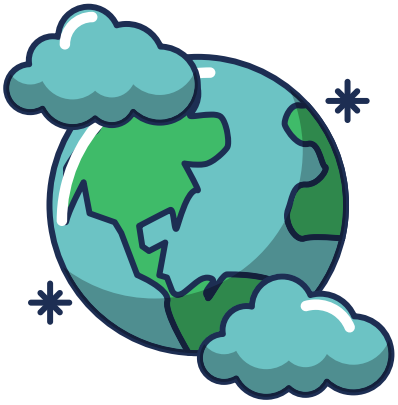

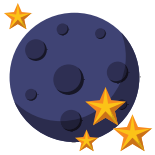

Why do you think it didn’t go directly to the moon?

Weight

Weight = Mass x g

g = acceleration
due to gravity

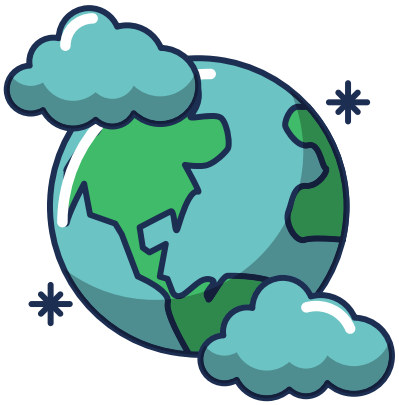

50 kg

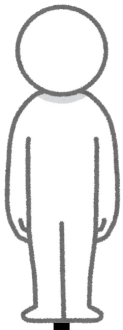

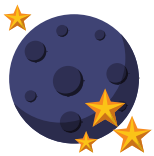

Earth:

Mass =

Weight =

Moon:

Mass =

Weight =

Joyfulmathswithruth

Weight in a lift/elevator

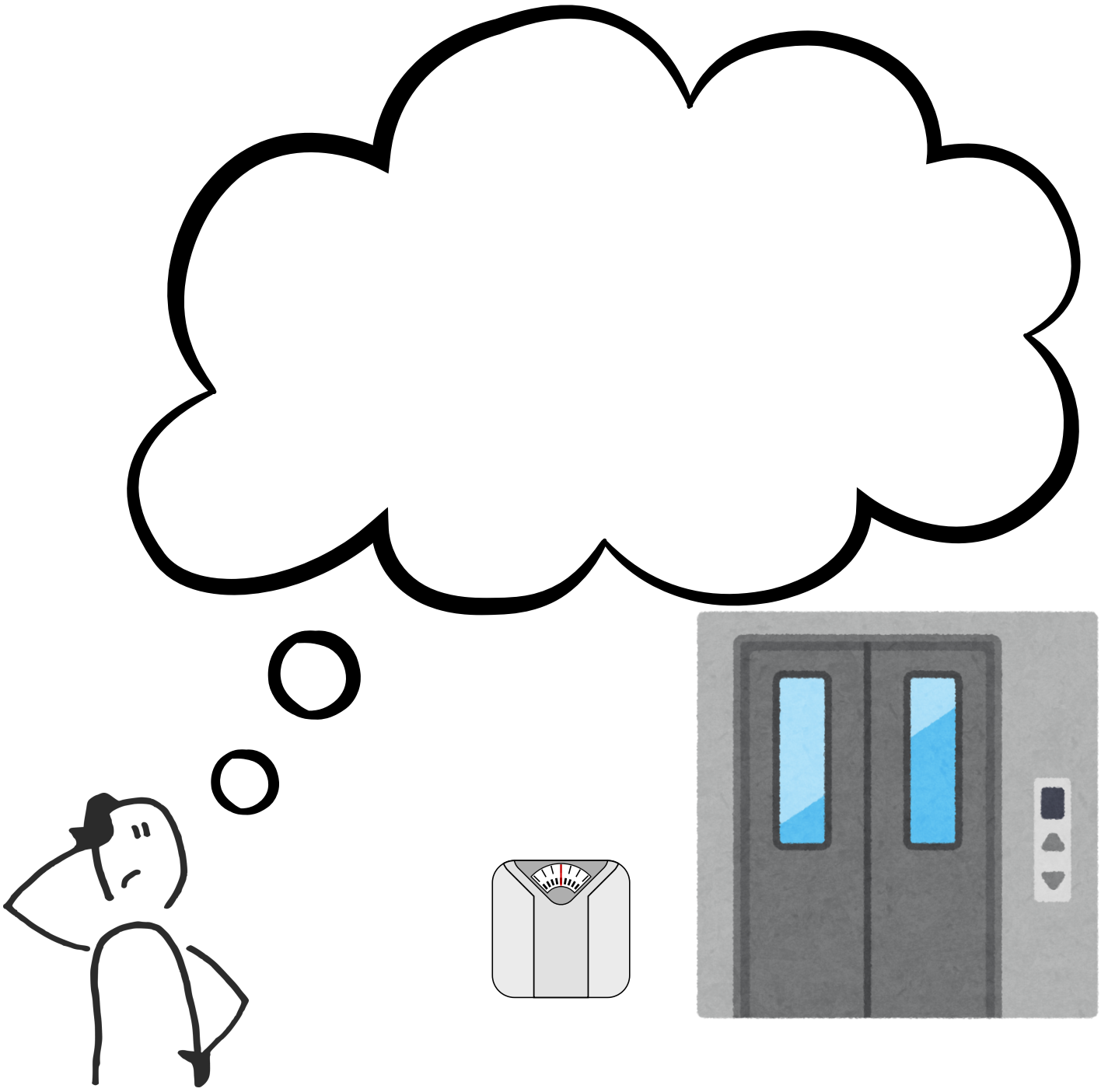

What do you think would happen if you weight yourself whilst in a lift/elevator?

Joyfulmathswithruth

Shape of the moon

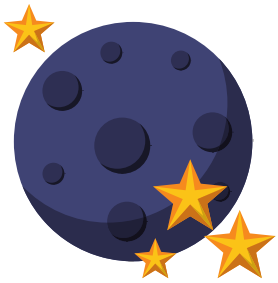

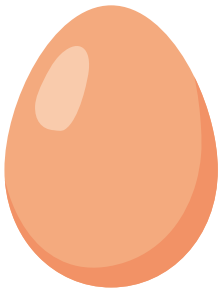

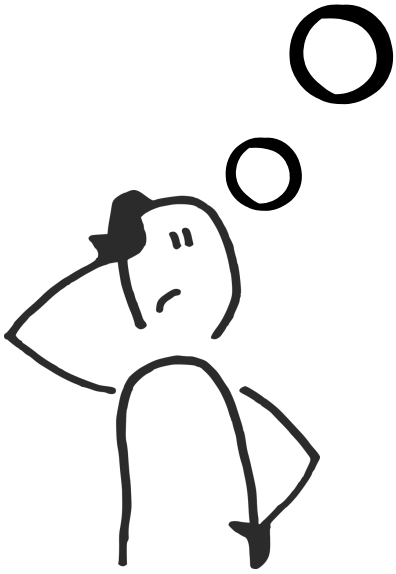

Why does the moon look round?

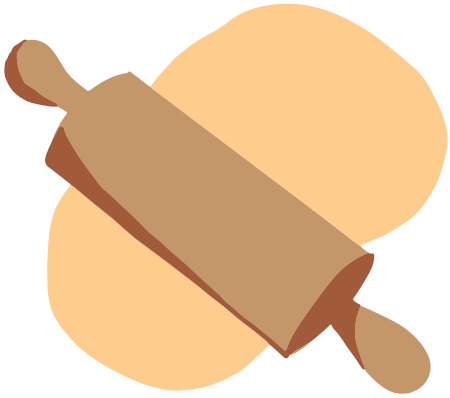

What would happen to some dough if you held it in the air? Why?

Joyfulmathswithruth

Thought experiment

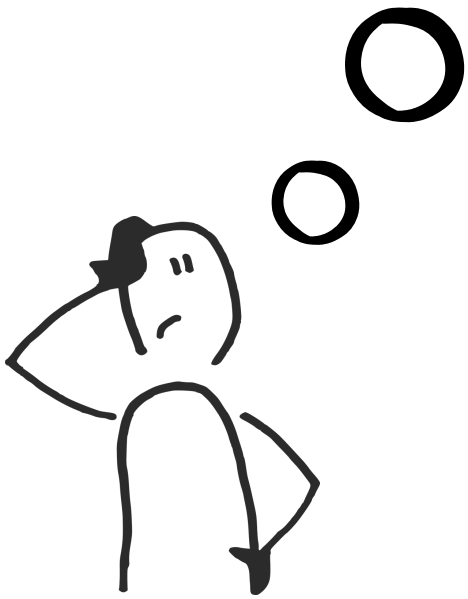

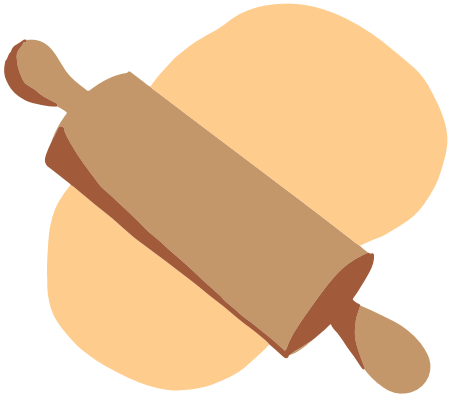

At home challenge:

Measuring the radius

Find as many circular objects as you can.
Measure the radius.
What units will you use? (cm, inches, m???)

Object:	Radius:

Create your own Moon Quiz:

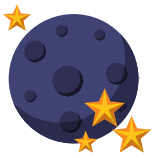

Question 1

True **False**

.....

.....

Question 2

True **False**

.....

.....

Question 3

True **False**

.....

.....

Create your own Gravity Quiz:

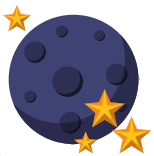

Question 4

True **False**

.....

.....

Question 5

True **False**

.....

.....

Question 6

True **False**

.....

.....